# ROCKET PARK

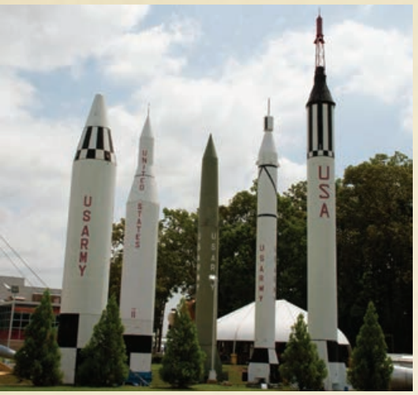


| | Weight (x1000 lbs) | Thrust (x1000 lbs) |
|---|---|---|
| Jupiter C | 66 | 83 |
| Juno II | | |
| Jupiter | | |
| German V-I | | |
| Saturn I | | |

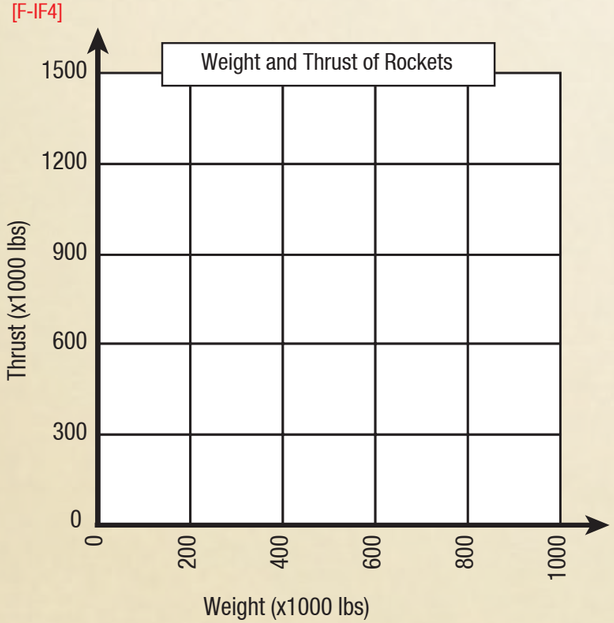

Make a scatterplot of the weight and thrust below. [F-IF4]

Find the rate of change in weight/thrust between the Jupiter C and Saturn I [F-IF6, S-ID7]

Approximate the y-intercept of the line of best fit. What does it mean in this context? [F-IF4, F-IF7]

Write an equation for the relationship between thrust and weight using function notation. Then use this function to find the range (weight) when the domain (thrust) is 500,000 lbs. [F-IF2, F-IF1]

Find the slope of the line between the Jupiter C and the Saturn I. Explain what the slope means in this context. [S-ID7]

Describe the correlation between the weight and thrust. [S-ID8]

Use the slope from above and the point for the Jupiter C to find the equation of the line. [A-CED2]

Use your equation to predict the approximate weight of a rocket to the nearest unit with a thrust of 500,000 lbs. [A-REI3, A-CED1, F-LE1]

# SHUTTLE PARK

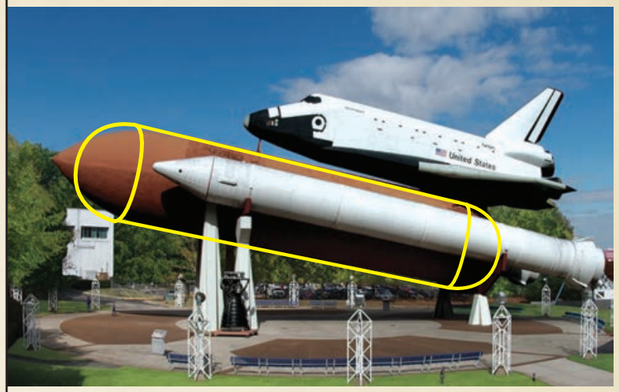

The External Tank is _____ ft long and _____ ft in diameter. It has a lift-off weight of _____ lbs. The Pathfinder orbiter is _____ ft long, _____ ft high, and has a wing span of _____ ft. It weighs _____ lbs. [N-Q1]

The External Tank is approximately two half spheres at the top and bottom of a cylinder. Find the surface area of the external tank using these formulas.

For a cylinder, the area of the sides is $2\pi rh$.
For a sphere, the area is $4\pi r^2$. [A-REI3]

If the budget for the metal that encases the external tank is $60,000, what is the most the metal should cost per square foot? [N-Q2]

Math Exploration

# Math Exploration Algebra 1

your journey starts here

U.S. Space & Rocket Center®

*created by* HUNTSVILLE CITY SCHOOLS PAVING THE WAY GRANT

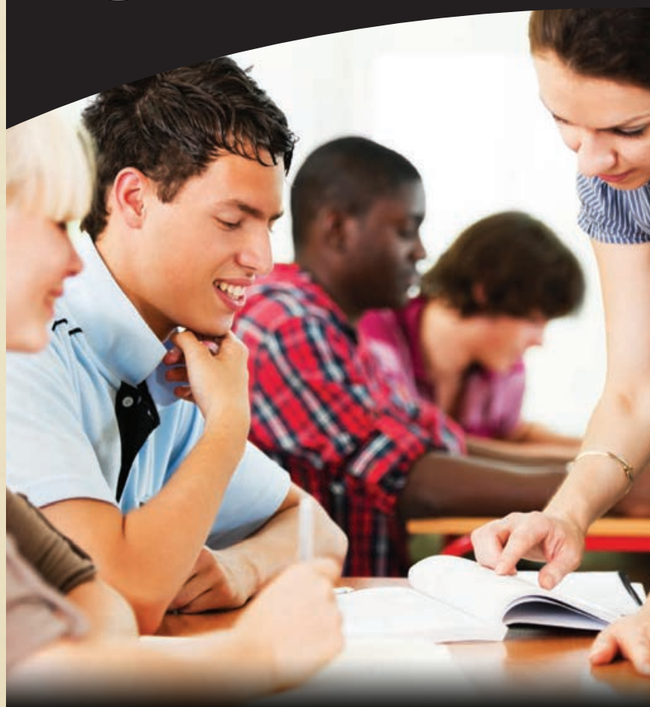

*These skill-based activities correlate to nationally-accepted mathematics standards and are aligned with Common Core Standards as well as the Alabama College and Career Ready Standards.*

# SATURN V HALL

Did you know there are different kinds of velocity?
Earth Fixed Velocity is velocity as observed from Earth.
Space Fixed Velocity is velocity as observed from Space.

| Apollo 11 Ascent Phase | Earth Fixed Velocity (ft/s) | Space Fixed Velocity (ft/s) |
|---|---|---|
| Liftoff | 1.5 | 1341 |
| Mach 1 achieved | 1054 | 2024 |
| Max dynamic pressure | 1653 | 2627 |
| S-IC center engine cutoff | 5321 | 6493 |
| S-IC outboard engine cutoff | 7852 | 9069 |
| S-IC/S-II separation | 7883 | 9101 |
| S-II center engine cutoff | 17405 | 18726 |
| S-II outboard engine cutoff | 21638 | 22691 |
| S-II/S-IV B separation | 21377 | 22700 |
| S-IV B 1st burn cutoff | 24238 | 25562 |
| Earth orbit insertion | 24244 | 25568 |

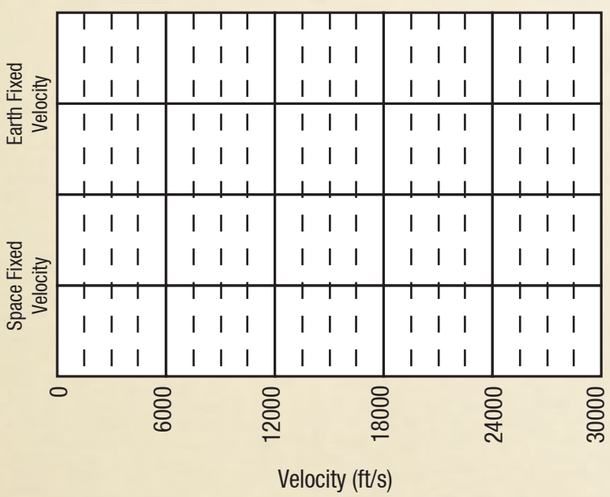

Create two parallel box plots on the graph below. [S-ID1]

Compare the two medians. What is the difference between them? [S-ID2]

Marshall Space Flight Center rotates about Earth's axis at approximately 1300 ft/s. How is this represented in the data and plot? [S-ID3]

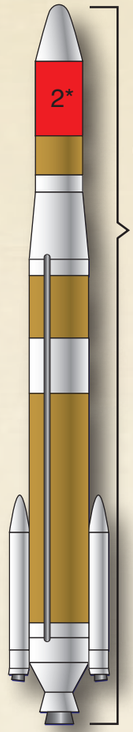


The ULA Delta IV Med+ (4.2) is currently a launch provider for the U.S. Air Force, Global Positioning System (GPS) and other payloads.

1. The length of the ULA Delta IV Med+ (4.2) is _____ ft _____in. Convert this to inches. [A-CED4]

*2. If the payload portion - the top cylindrical portion excluding the nose cone - is approximately 37 feet tall and the payload volume is 4911 $ft^3$, what is the diameter of the payload portion? [A-CED4]

Recall: The volume of a cylinder is $V = \pi r^2 h$

## MOON MODEL

The area around a moon base is mapped out in a grid of one mile squares with the base at (0,0). A moon buggy leaves the moon base to map out gravitational anomalies and follows a path of $y = x^2 + 2x + 9$.
In order to extend its mission, the buggy commander requests more fuel. A fuel truck leaves the moon base in a linear direction of $y = 8x$.

At what coordinates will the fuel truck intersect the path of the moon buggy? Recall: $d = \sqrt{(x_2 - x_1)^2 + (y_2 - y_1)^2}$ [A-REI7]

How far will the fuel truck need to travel to reach the moon buggy? [A-REI11]

If the fuel truck travels at 5 miles per hour, how long will it take the fuel truck to reach the moon buggy? [F-IF5]

## THE FORCE [F-BF2]

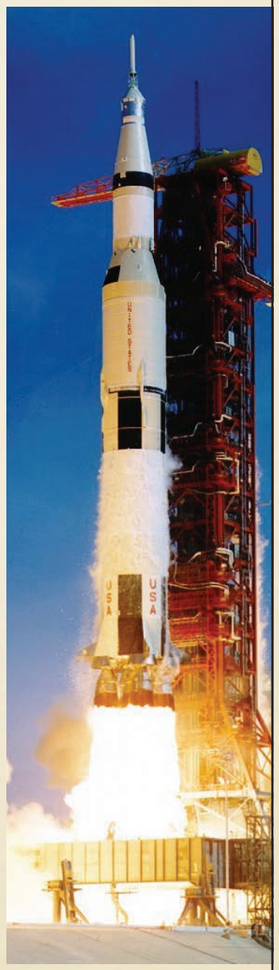

The countdown at "The Force" begins at T-minus 42 hours.
42 hours = _____ seconds.

Close to lift off we hear the announcer saying "10, 9, 8, 7, 6,..." Then the rocket lifts off at a 0.
What if the count down were different?
Really different.
What if instead of 10, 9, 8 , ...,
it was 8000, 4000, 2000, ...

What would the next 4 counts be?

Is the new countdown geometric or arithmetic?

If it is arithmetic, what is the common difference?

If it is geometric, what is the common ratio?

With the new countdown, will the rocket ever lift off? Explain why or why not.

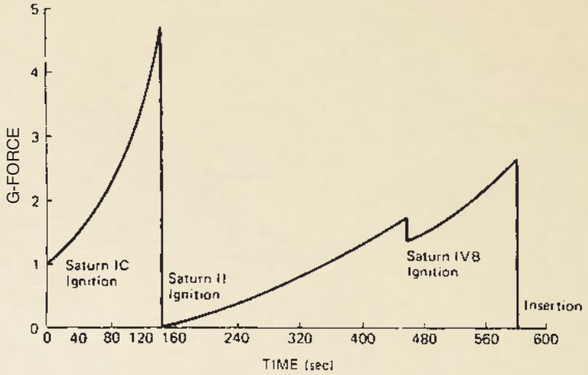

Figure 2. Typical Apollo launch profile – Saturn V launch vehicle.

This graph comes from the biomedical results of Apollo 11 at the NASA Life Sciences Divison Archives.

During what interval(s) is S-IC ascent acceleration increasing?

During what interval(s) is the S-II ascent acceleration increasing?

During what interval(s) is the S-IVB ascent acceleration increasing?

How many minutes after liftoff is the Saturn V at maximum acceleration?
What is the maximum acceleration?

What is the average rate of change of the acceleration per second for the interval from 0 to 2.5 minutes?